Name:_____

Draw the Venn diagram for $\sim p \wedge (q \vee \sim r)$.

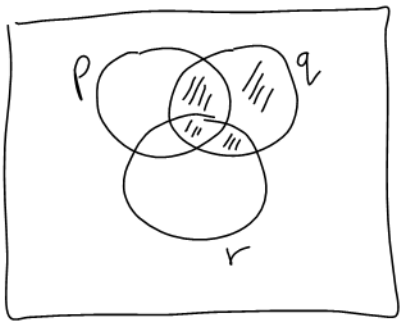

q

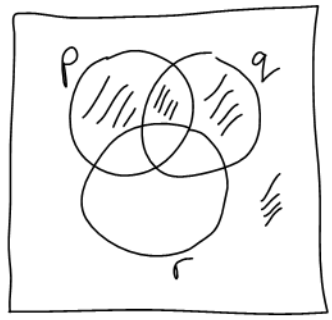

$\sim r$

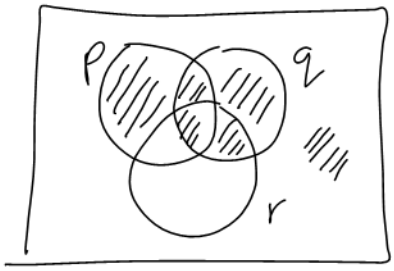

$q \vee \sim r$

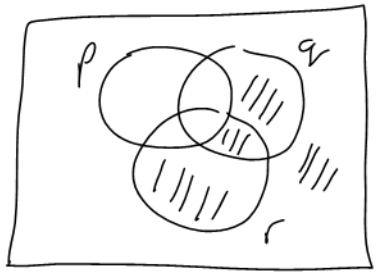

$\sim p$

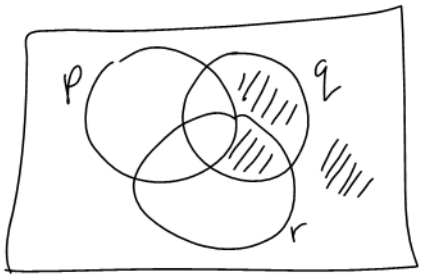

$\sim p \wedge (q \vee \sim r)$